PK 4 Classroom Kid Bits

WEEK OF: May 18- May 22

DAILY SCHEDULE IS ATTACHED

REVIEW WEEK

The Letter: ALL

(Worksheets are attached)

Books we are Reading!

ANY BOOKS.

SCIENCE:

Collect items from around the house and use as an experiment to see which sink or float.

Craft/Extended Learning:

Graduation Crafts!

MATH:

Writing 1-20

Counting by 2s,5s,10s

Domino adding

Be sure and check online for teacher readings and educational videos.

http://www.trinityschoolsa.com/educational-videos

User Name: parent

Password: Trinity20

Religion:

ACTS 8:26-40

"The Man from Africa"

- Talk about sharing the love of Jesus and why it is important to share his message!
-

ABC MOUSE LOGIN

User/Email: ron@tlcsanangelo.com

Password: trinity1

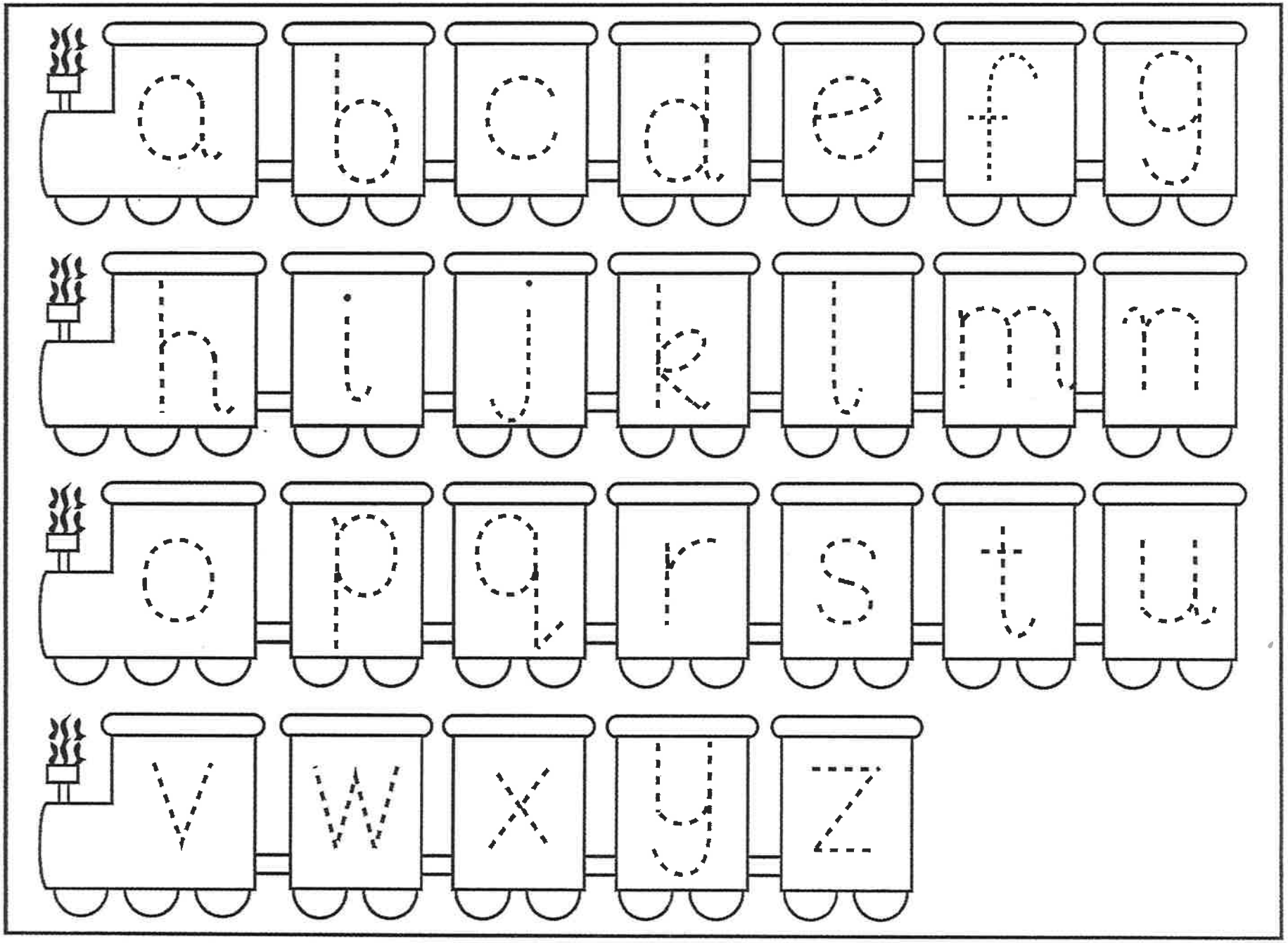

Copyright © 2013 www.worksheetfun.com All rights reserved

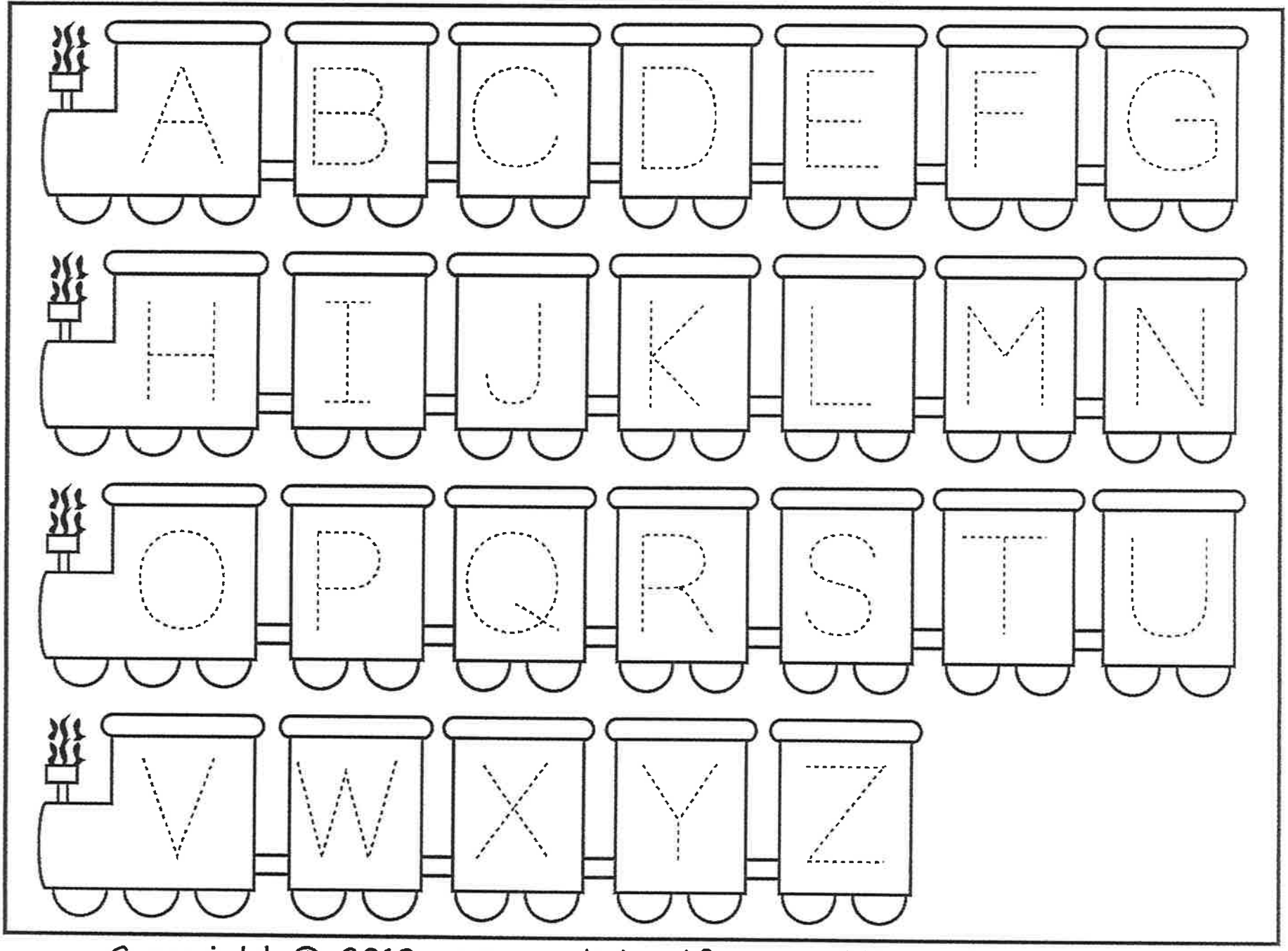

Copyright © 2013 www.worksheetfun.com All rights reserved

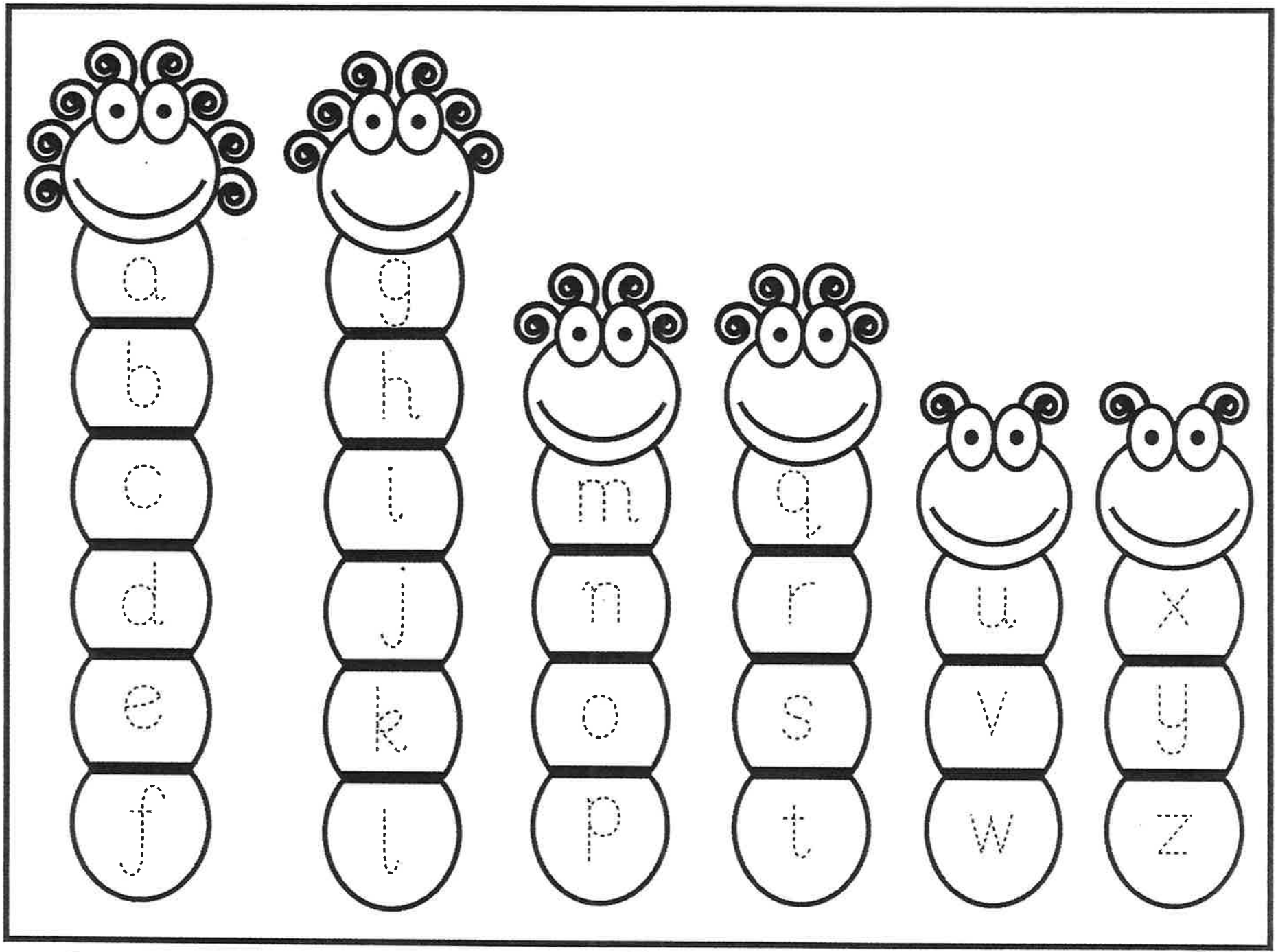
a
b
c
d
e
f
g
h
i
j
k
l
m
n
o
p
q
r
s
t
u
v
w
x
y
z

www.worksheetfun.com

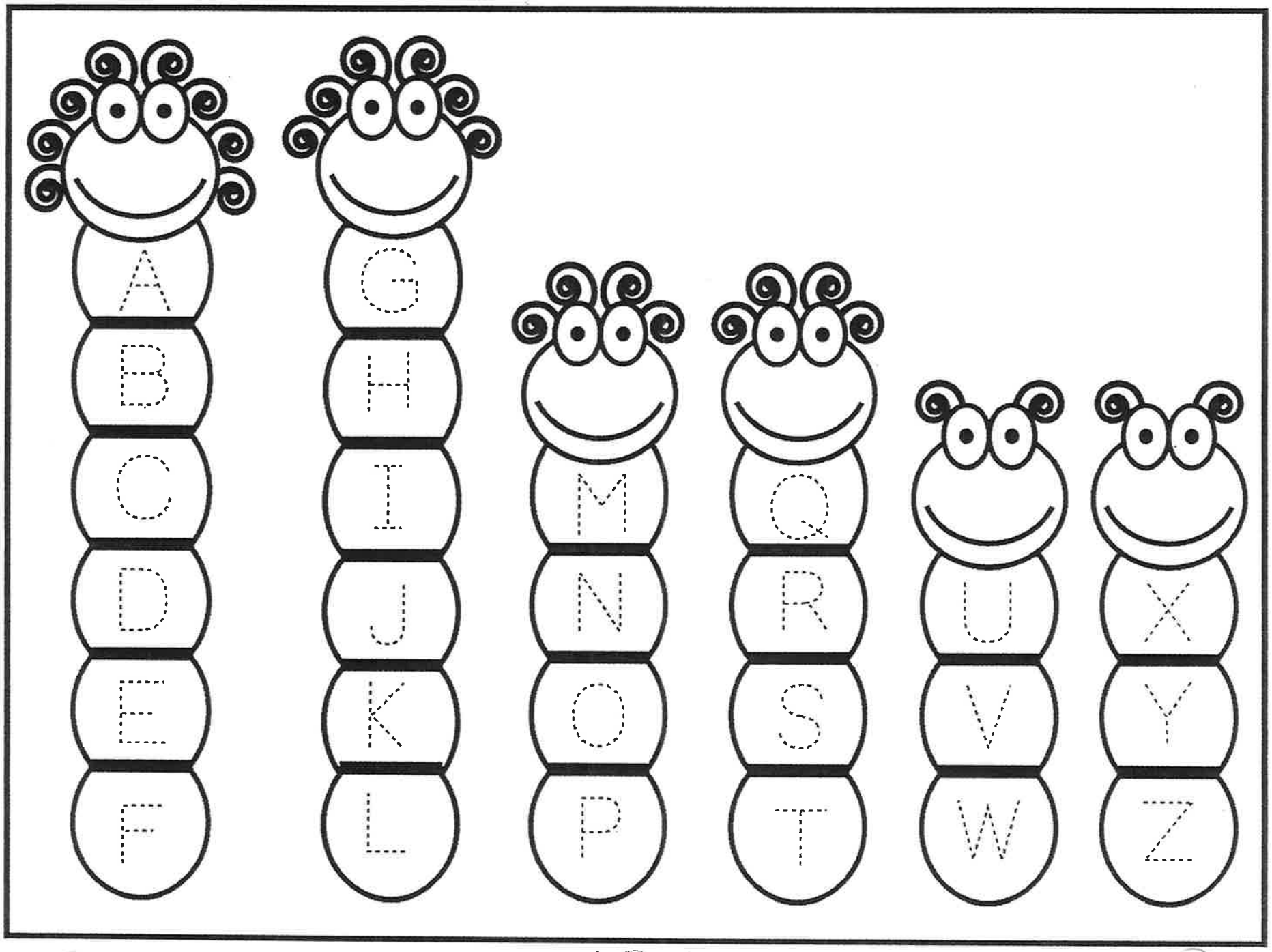

www.worksheetfun.com

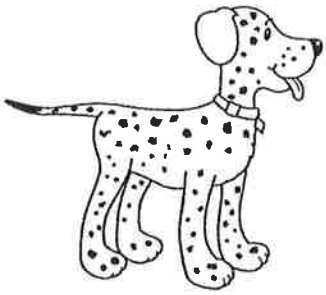

Domino Addition

Help Spot add up the dots on the dominoes!

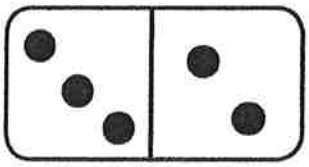

3 + 2 = 5

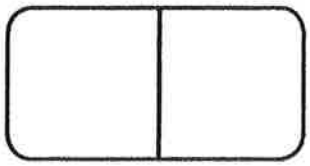

___ + ___ = ___

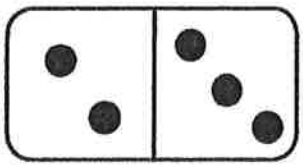

___ + ___ = ___

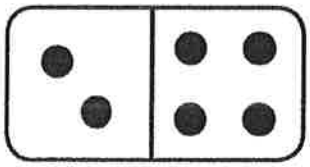

___ + ___ = ___

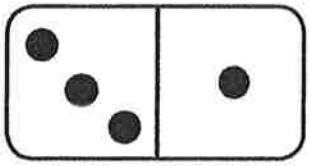

___ + ___ = ___

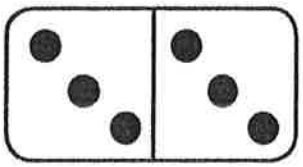

___ + ___ = ___

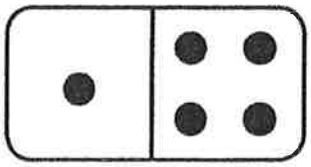

___ + ___ = ___

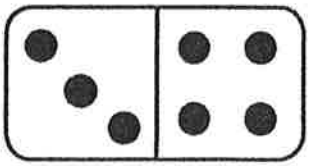

___ + ___ = ___

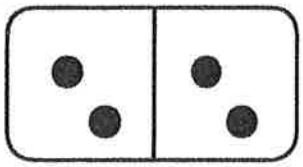

___ + ___ = ___

Copyright © 2011-2012 by Education.com

More worksheets at www.education.com/worksheets

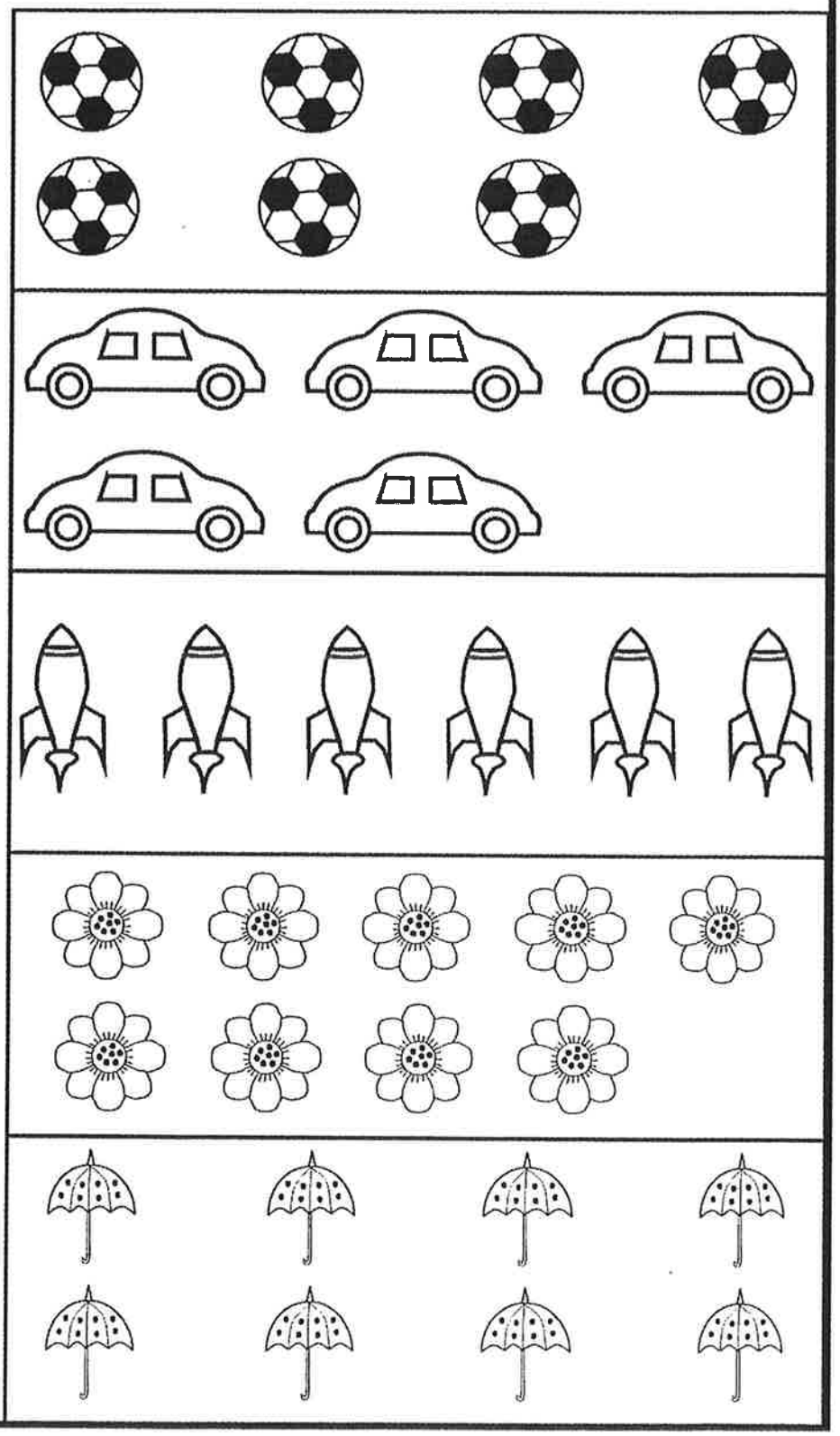

Draw a line from each number to the matching set of objects.

8

9

5

7

6

amazingworksheets.blogspot.com

Count, add and write the correct number in the box.

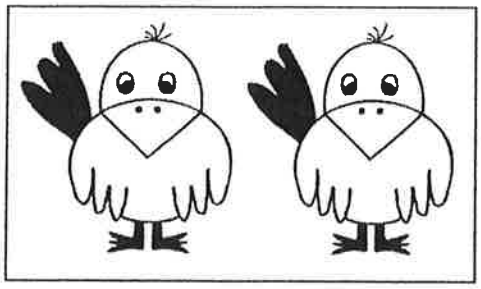

+

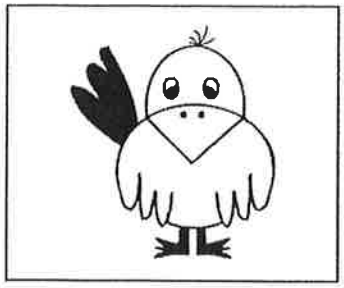

=

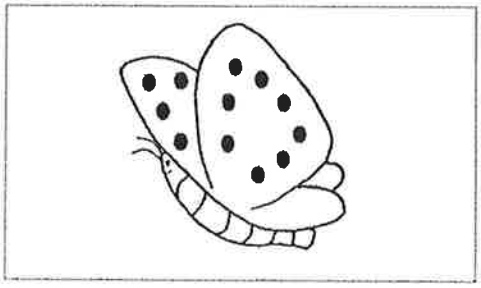

+

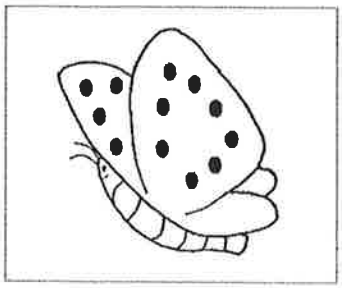

=

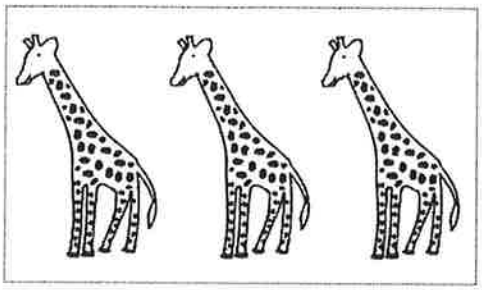

+

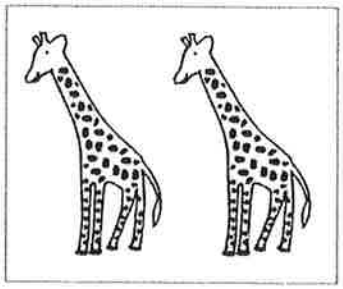

=

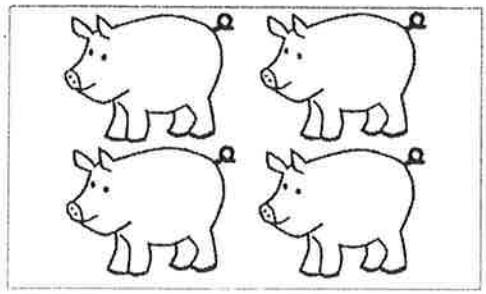

+

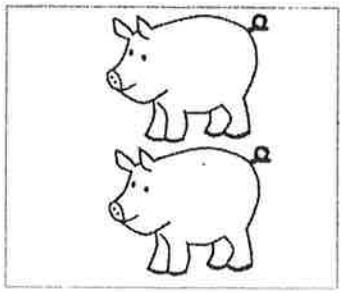

=

www.worksheetfun.com

Subtract

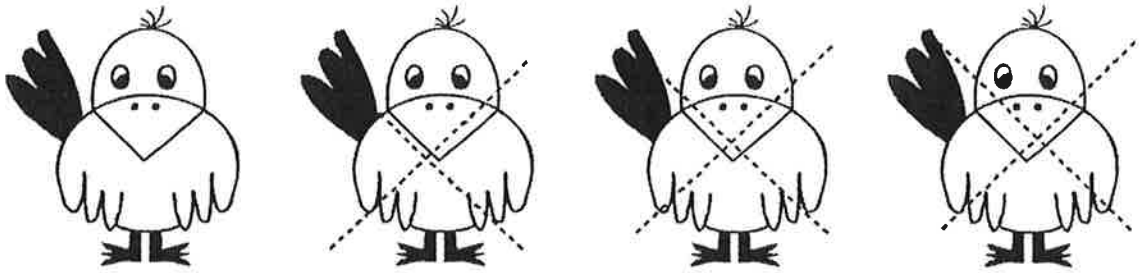

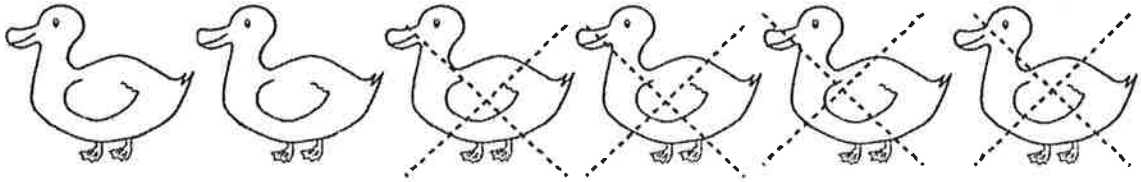

4
-3

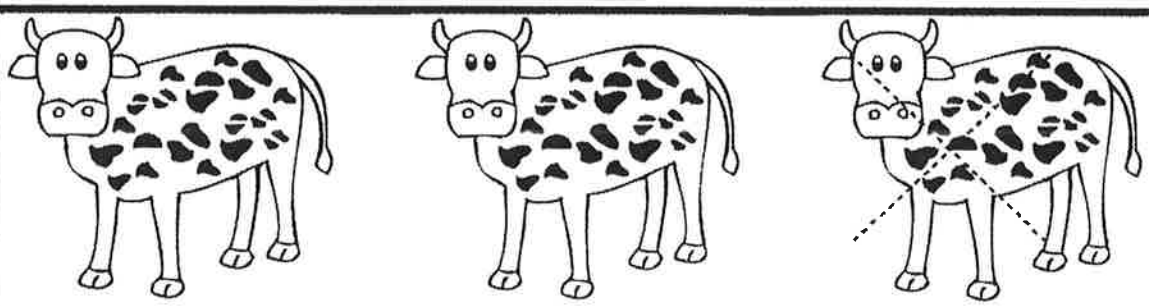

6
-4

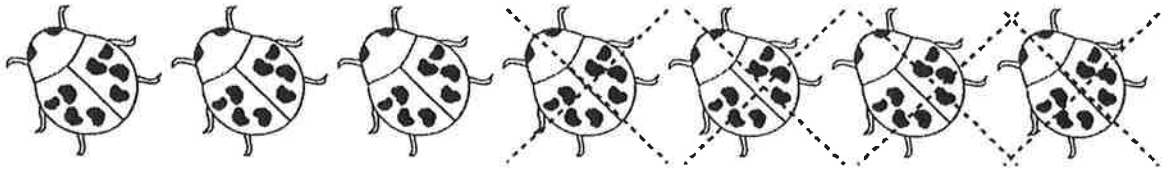

3
-1

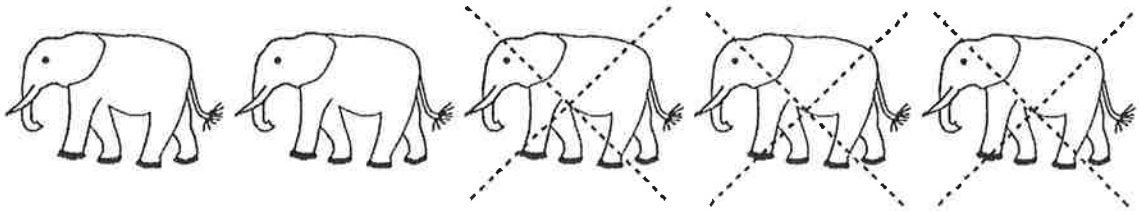

7
-4

5
-3

Spot the difference

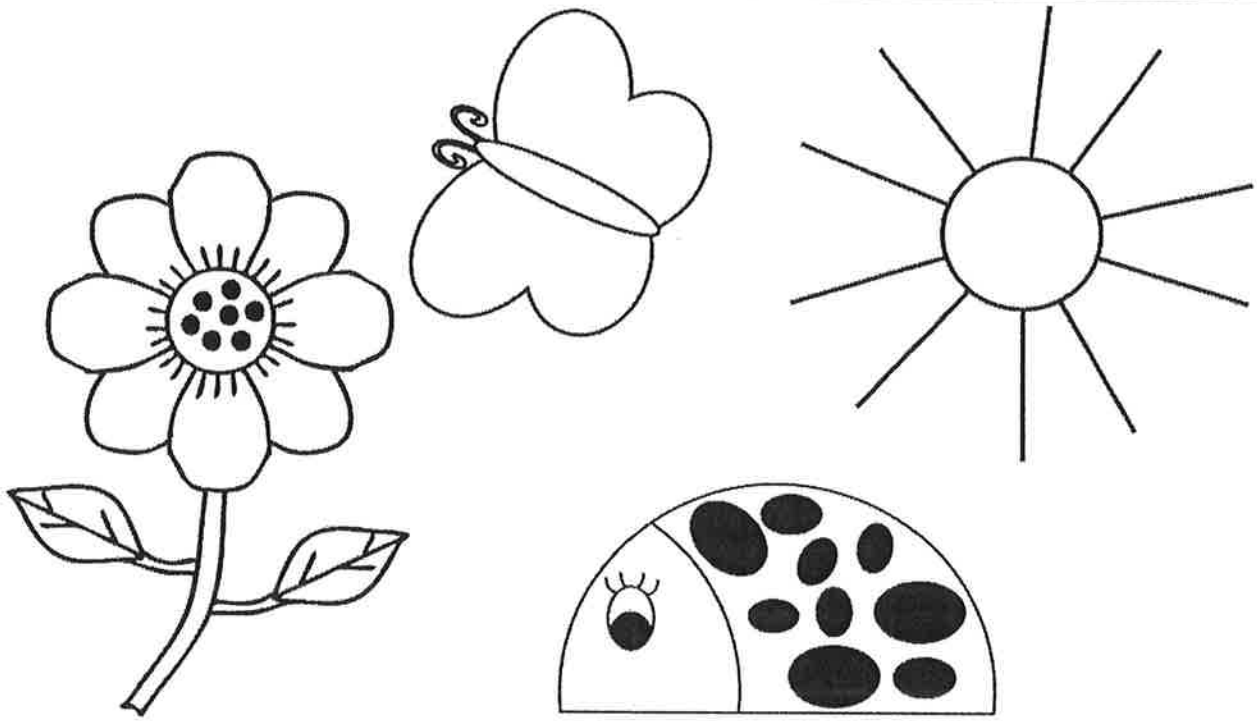

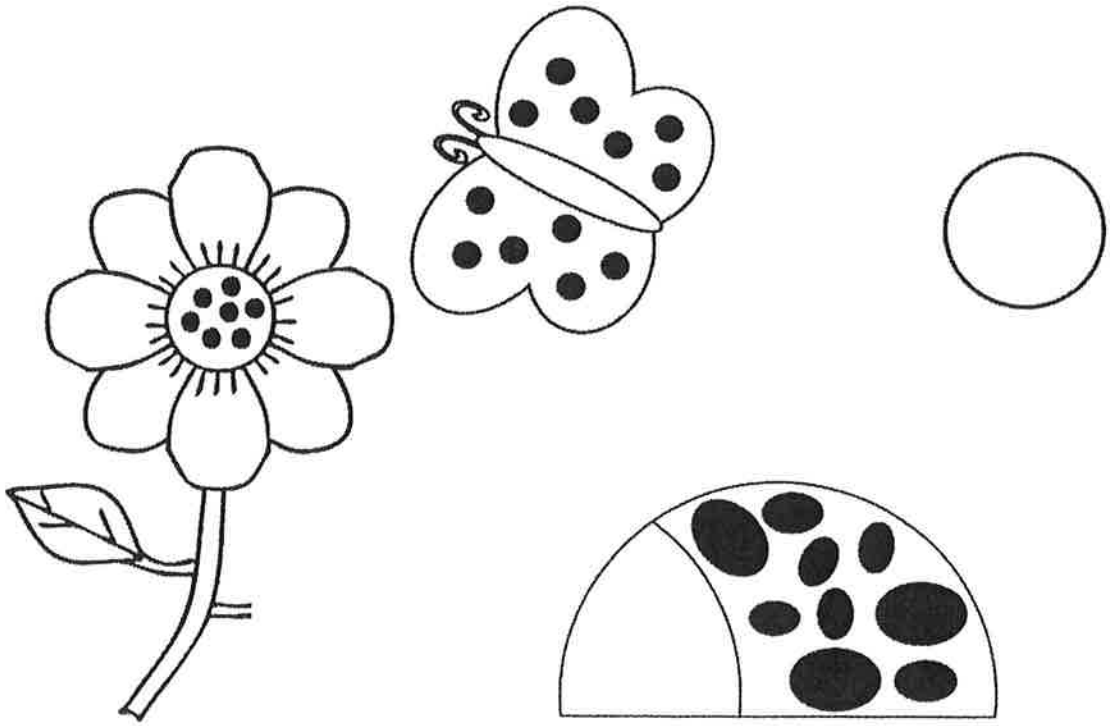

Find 4 differences.

Copyright © 2013 www.worksheetfun.com All rights reserved

Spot the difference

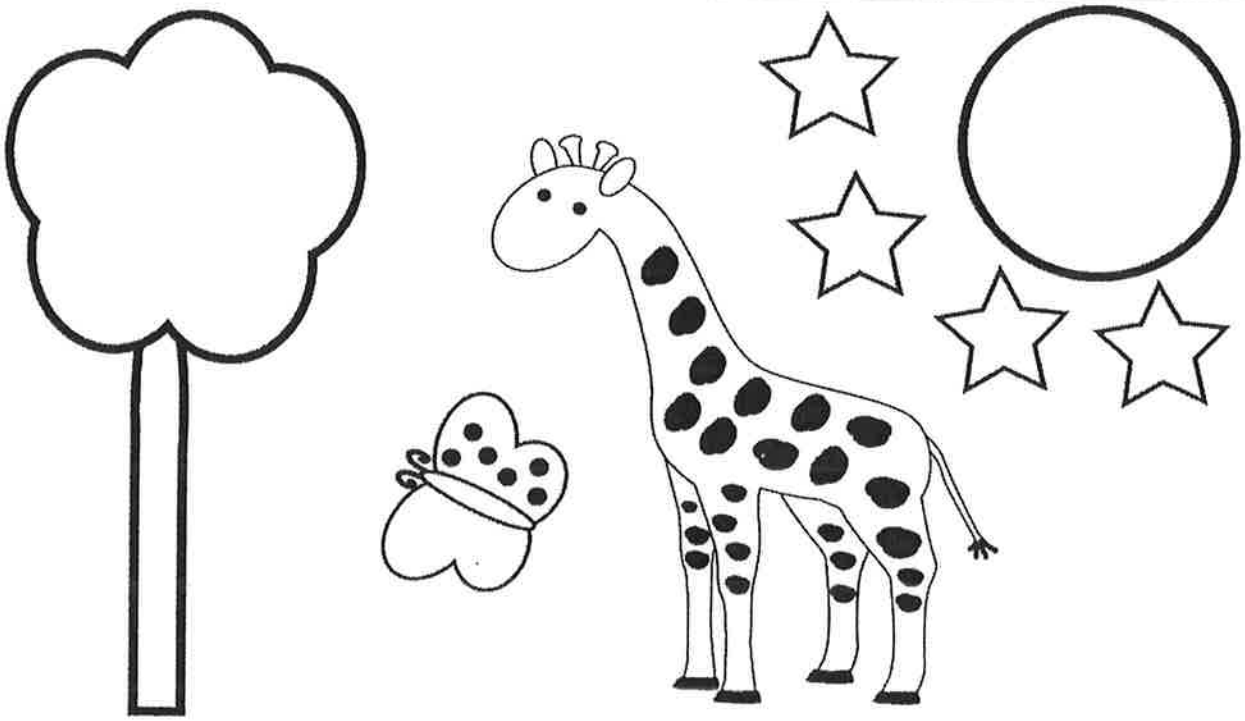

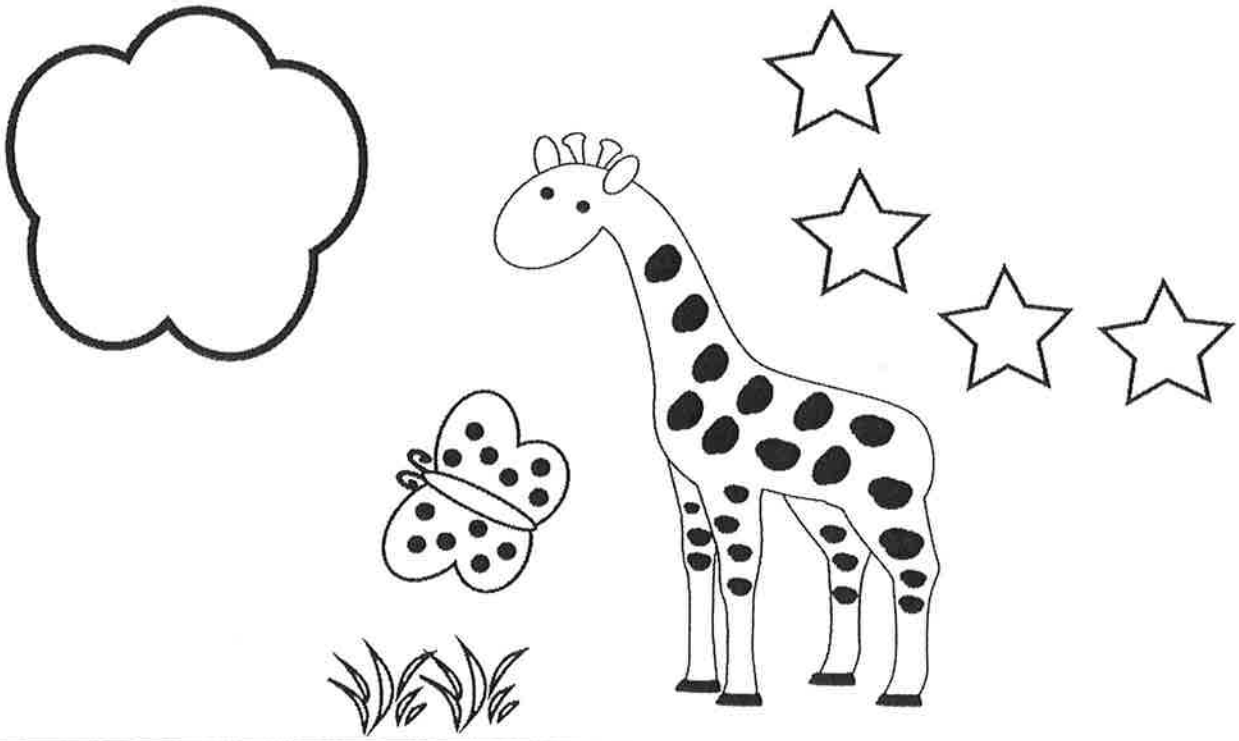

Find 5 differences.

Copyright © 2013 www.worksheetfun.com All rights reserved